13 How many

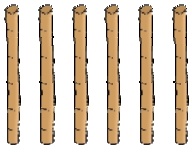

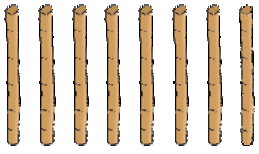

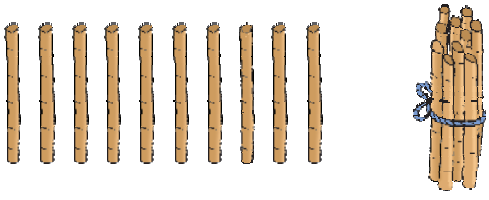

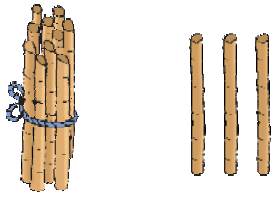

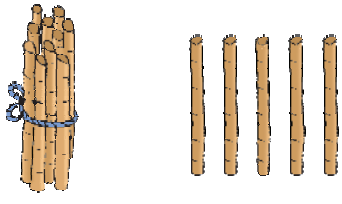

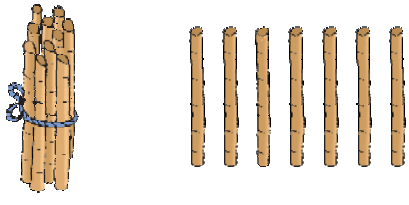

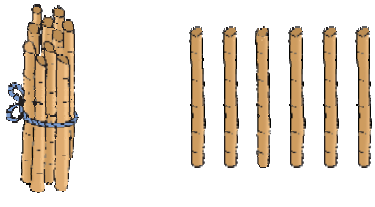

Write the number of sticks.

How many beads?

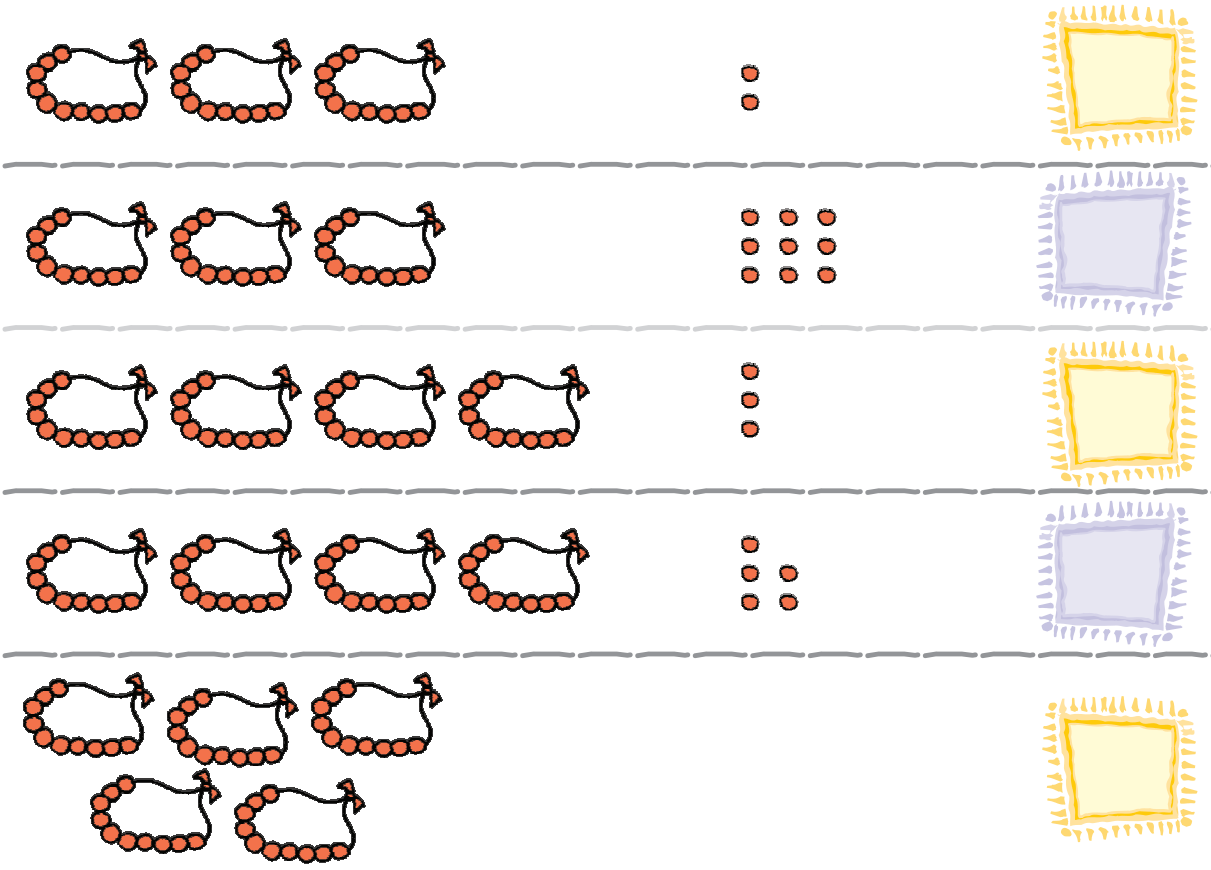

How much will the bananas cost?

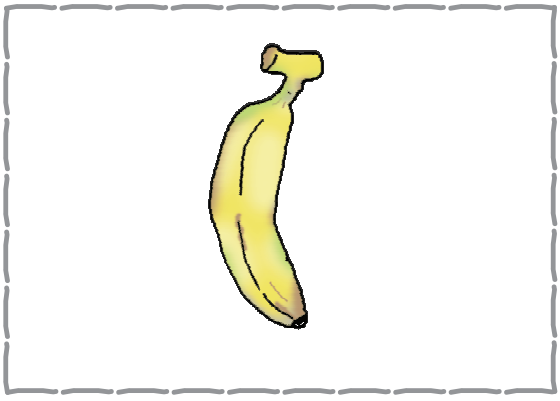

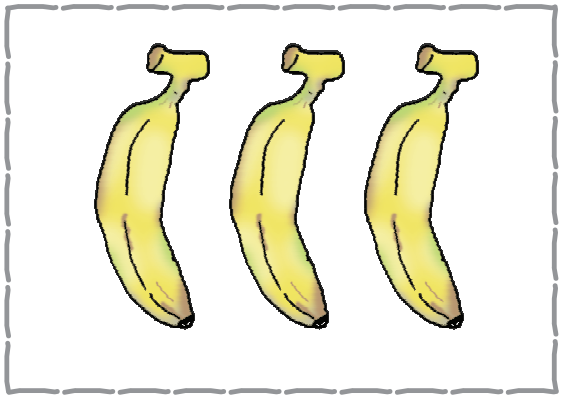

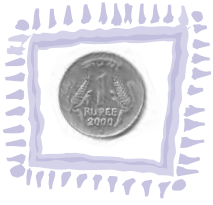

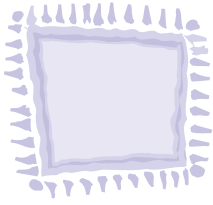

Give number name

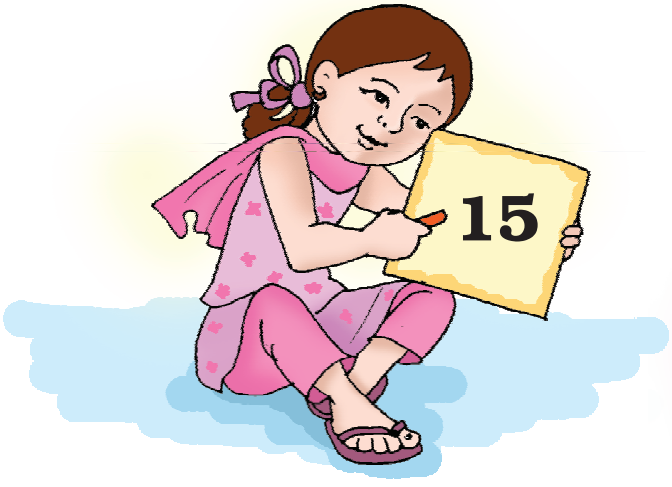

How many tens

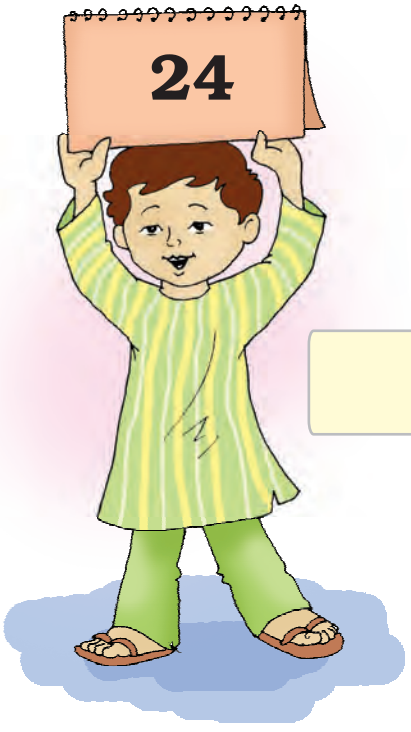

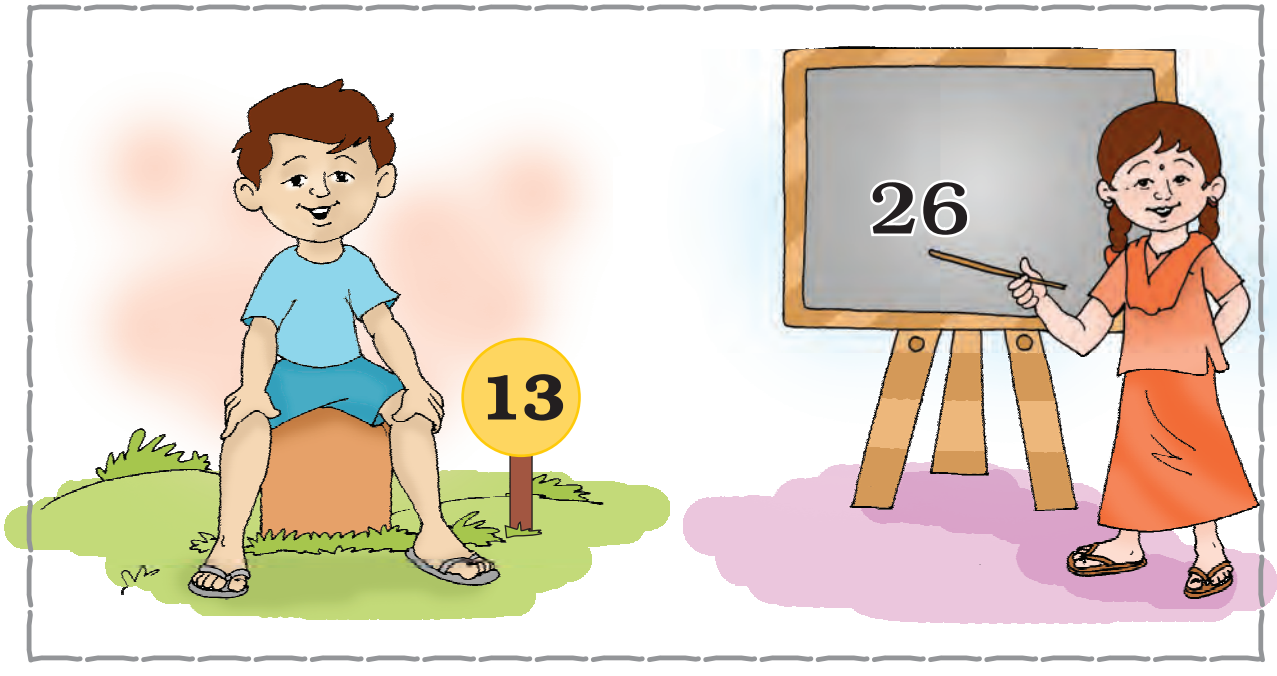

Which is the bigger number?

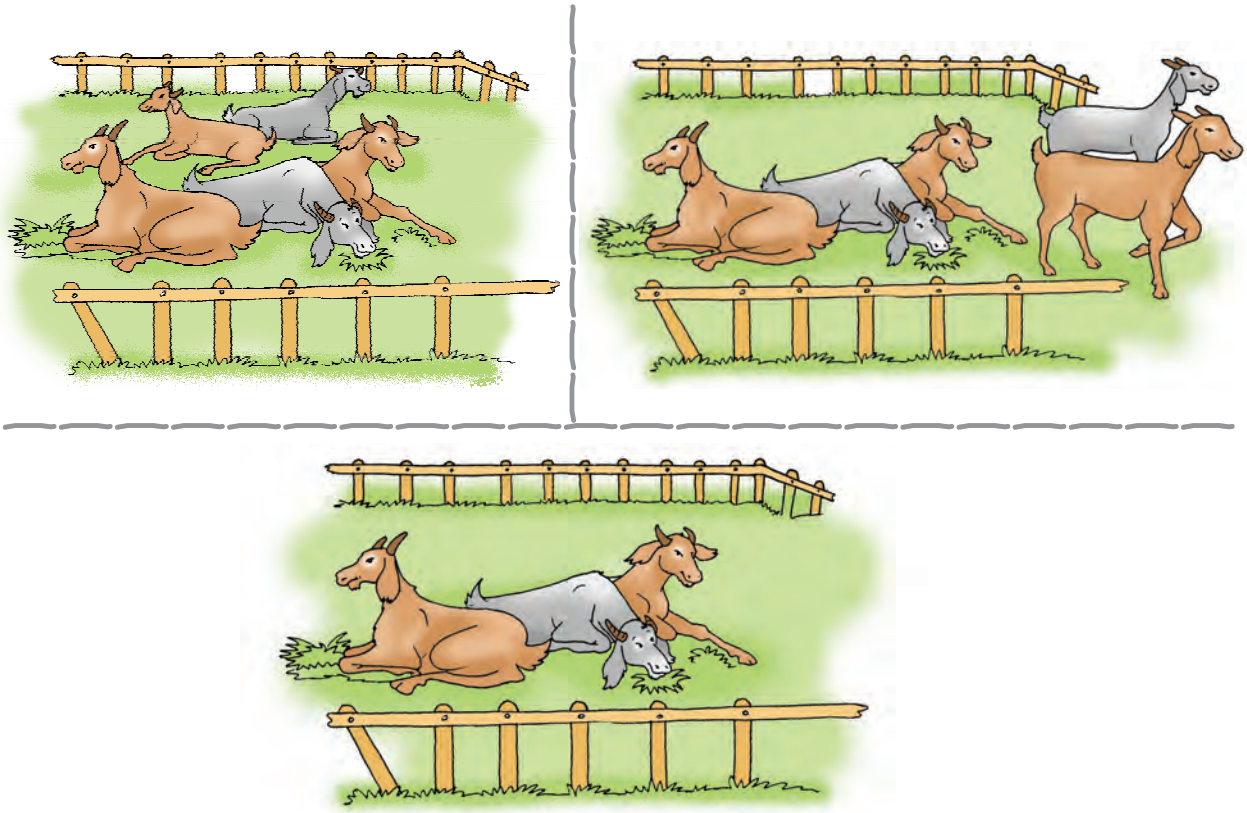

Develop a story on the pictures and narrate in the class.

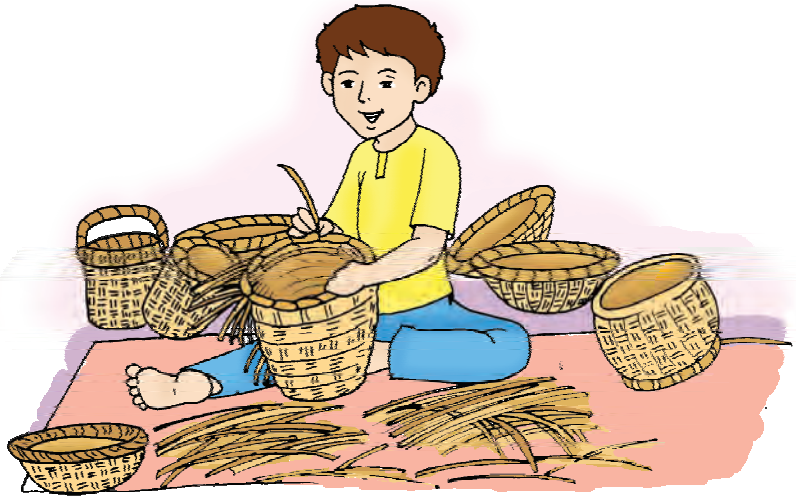

Billu